NAB Competition 2021- II - LKG & UKG

National Analytical Brains Competition 2021-II- LKG & UKG

* Required

1. Email *

2. Name *

3. Registration ID *

4. Contact Number (registered one) *

Mathematical Ability

All question are mandatory. Please note there is no negative marking:

5. 1. Which numbers come before and after 4?

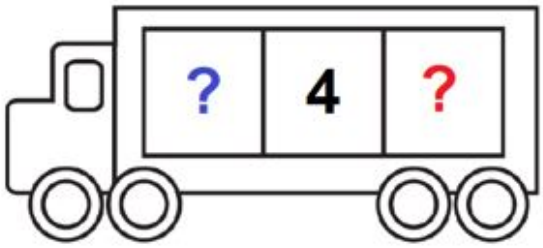

Mark only one oval.

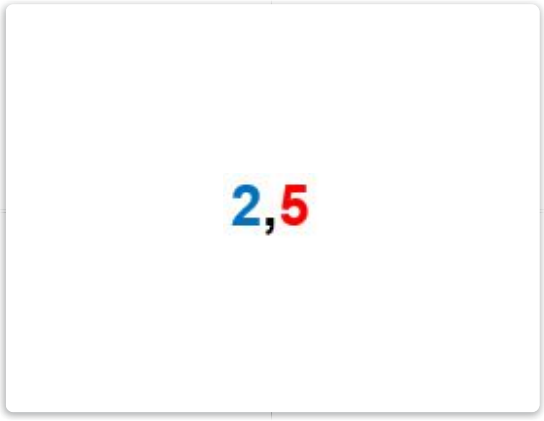

Option 1

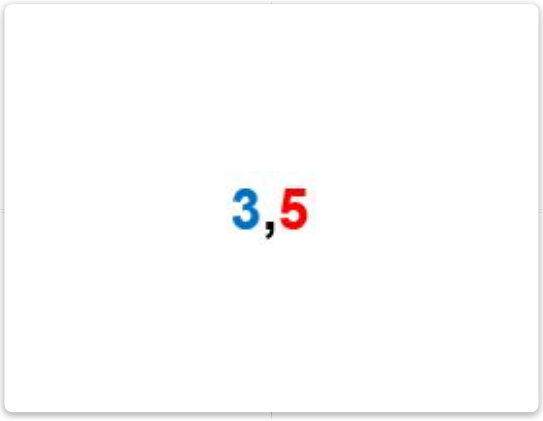

Option 2

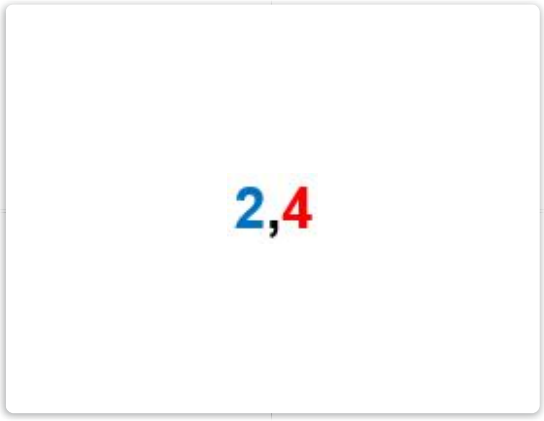

Option 3

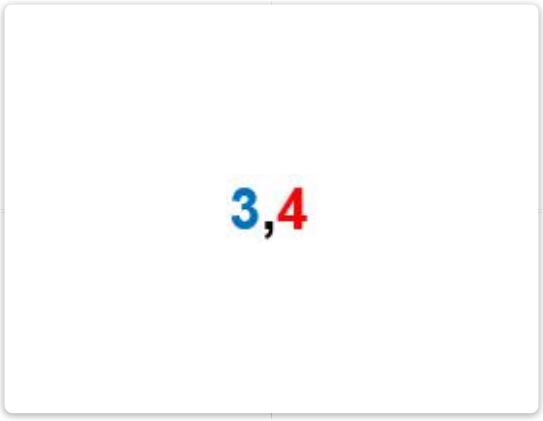

Option 4

6. 2. Find the greatest number.

Mark only one oval.

- 36
- 29
- 38
- 39

7.

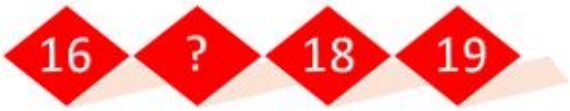

3. Find the missing Number

Mark only one oval.

- 17
- 16
- 19
- 18

8. 4. If we interchange the digits in the tens and one's place of 78, then what will be the new number.

Mark only one oval.

- Seven Eight
- Seventy Eight
- Eighty Seven
- None of these

9. 5. Which sign (< , > and =) will come in the below question :

56__65

Mark only one oval.

- <
- >
- =
- None of These

10.

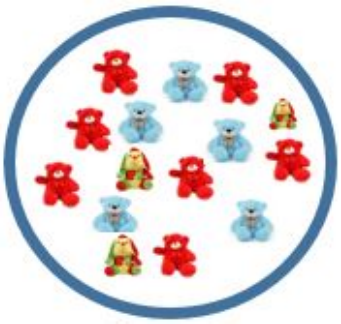

6. How many red teddies are there?

Mark only one oval.

- 15
- 9
- 7
- 10

11.

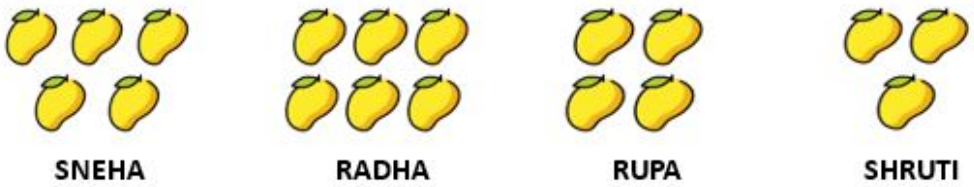

7. Who has least number of mangoes?

Mark only one oval.

- Sneha
- Rupa
- Radha
- Shruti

12.

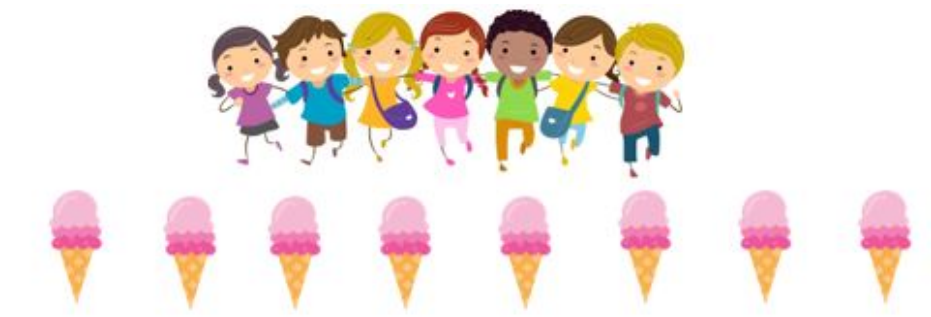

8. Are there enough ice-creams for every child?

Mark only one oval.

- Yes
- No

13.

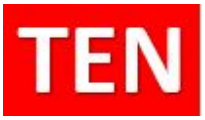

9. How do you write this number using digits?

Mark only one oval.

- 7
- 9
- 10
- 8

14.

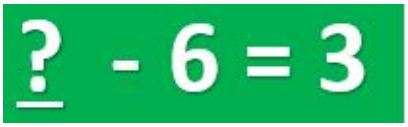

10. What will come in place of "?":

Mark only one oval.

- 8
- 7
- 9
- 10

15. 11. Which picture shows 4+2 =6

Mark only one oval.

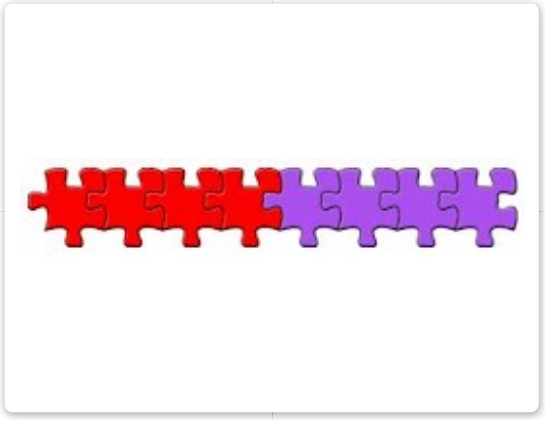

Option 1

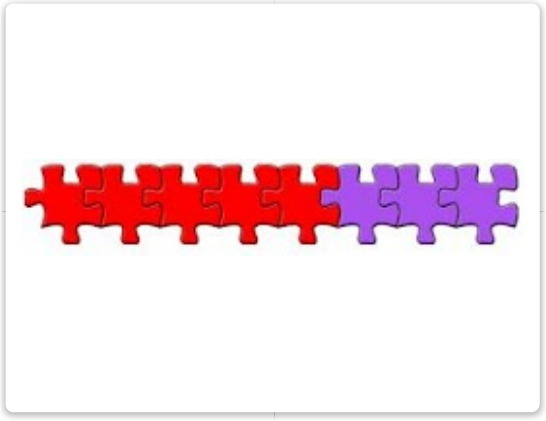

Option 2

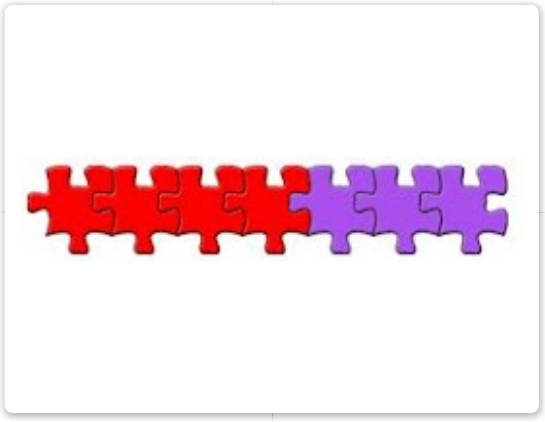

Option 3

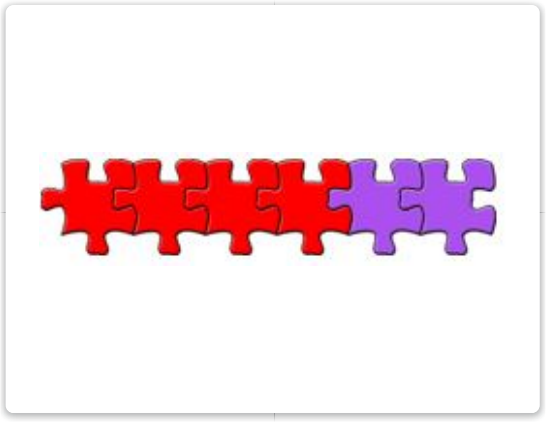

Option 4

16. 12. What is the successor of 28 ?

Mark only one oval.

- 26
- 28
- 27
- 29

17.

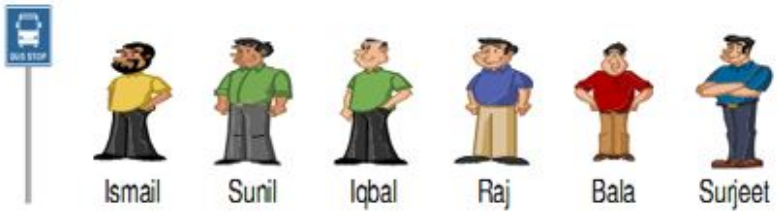

13. What is the position of Raj ?

Mark only one oval.

- 2nd
- 6th
- 1st
- 4th

18. 14. How do you make 3?

Mark only one oval.

- 5 - 4
- 8 - 6
- 7 - 4
- 2 - 0

19.

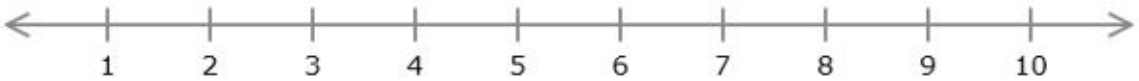

15. Which number comes just between 4 and 6?

Mark only one oval.

- 5
- 4
- 6
- 0

20.

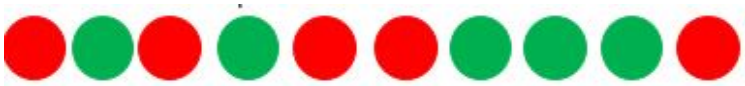

16. Which option is correct:

Mark only one oval.

- Red balls are more
- Green balls are more
- Both are equal
- Green balls are less
- Red balls are less

21. 17. Which one is not correctly matched:

Mark only one oval.

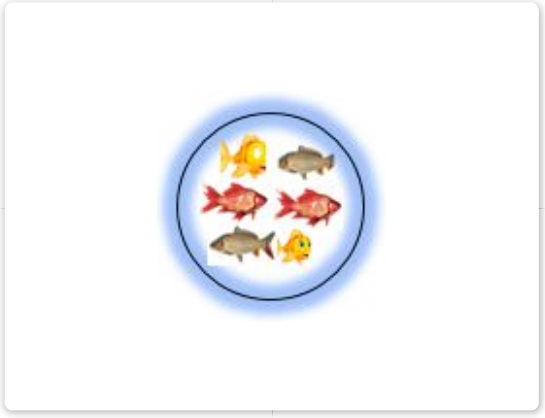

Six

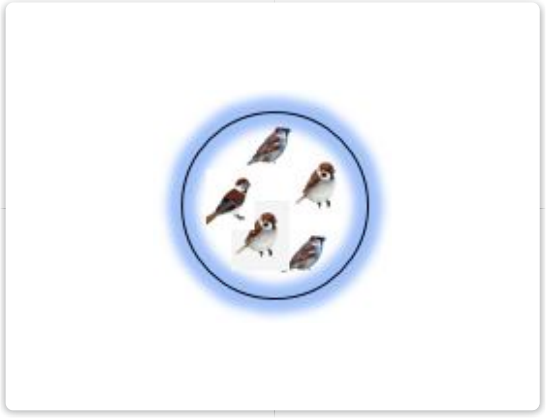

Five

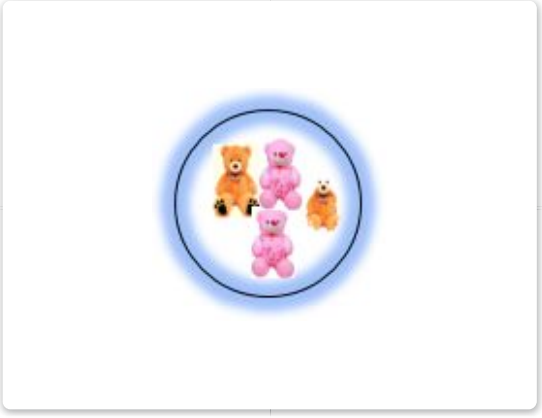

Four

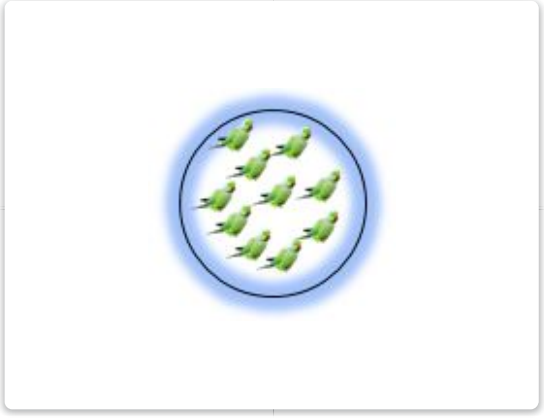

Nine

22.

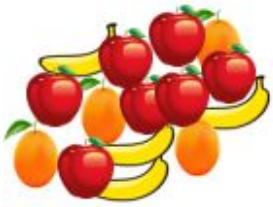

18. Total number of fruits are:

Mark only one oval.

- 15
- 14
- 16
- 12

23. 19. Which picture shows 5 – 2 = 3?

Mark only one oval.

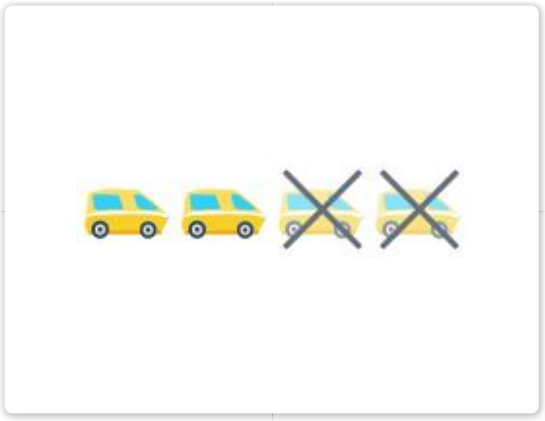

A

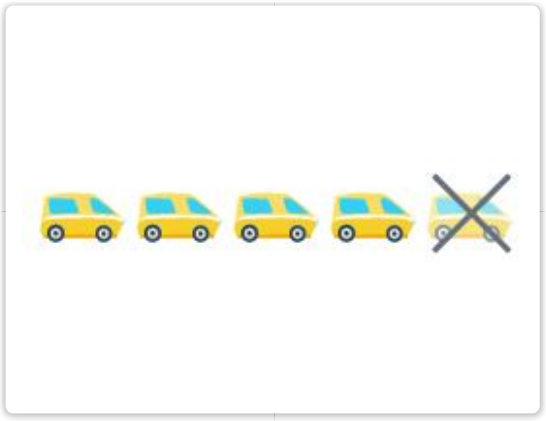

B

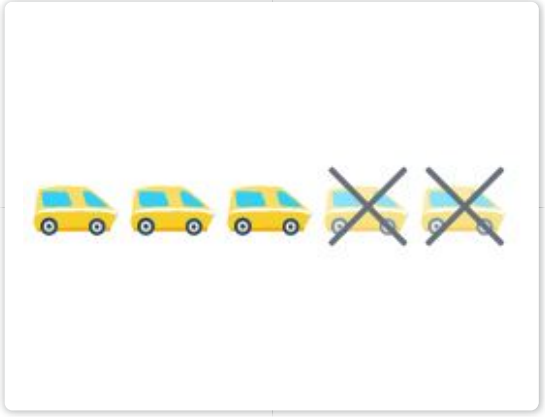

C

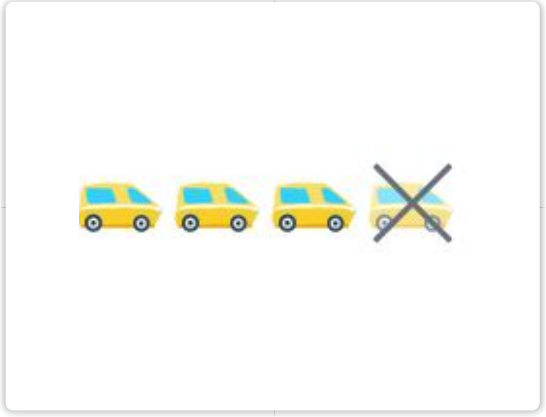

D

24.

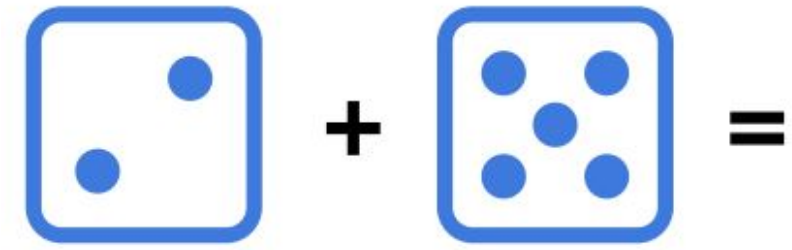

20. How many total Dots are there?

Mark only one oval.

- 6
- 7
- 8
- 9

Logical Reasoning Ability

All question are mandatory. Please note there is no negative marking:

25.

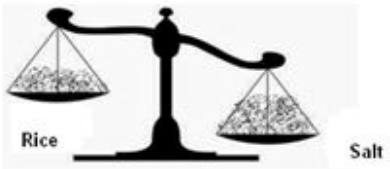

21. Which one is more heavy?

Mark only one oval.

- Rice
- Salt
- Both are Equal
- None of These

26. 22. Find the odd one out

Mark only one oval.

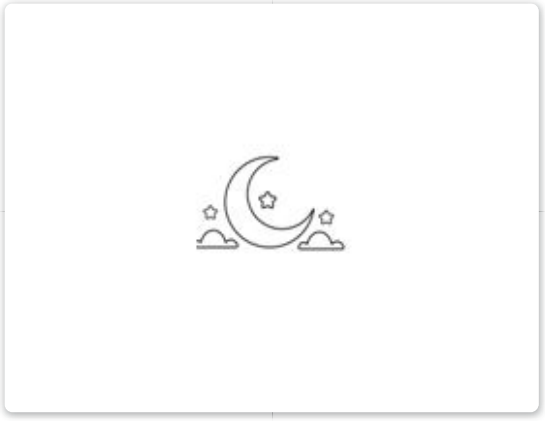

Option 1

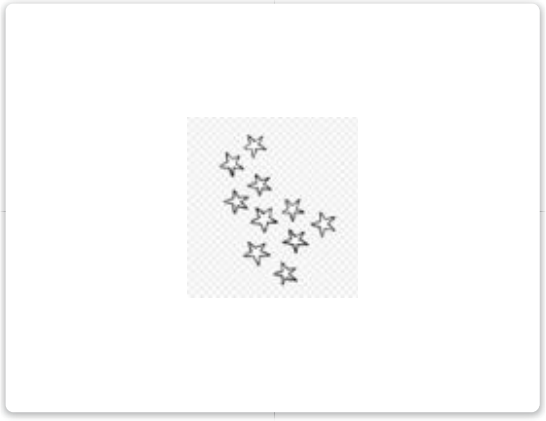

Option 2

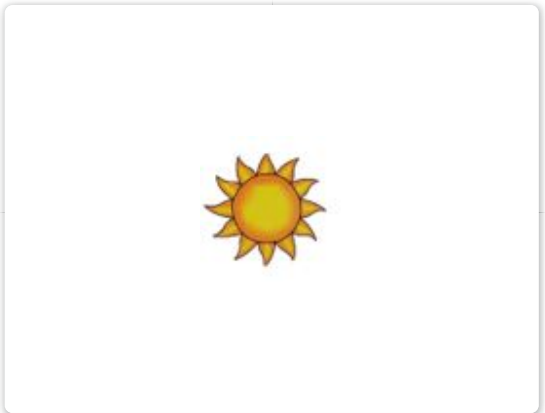

Option 3

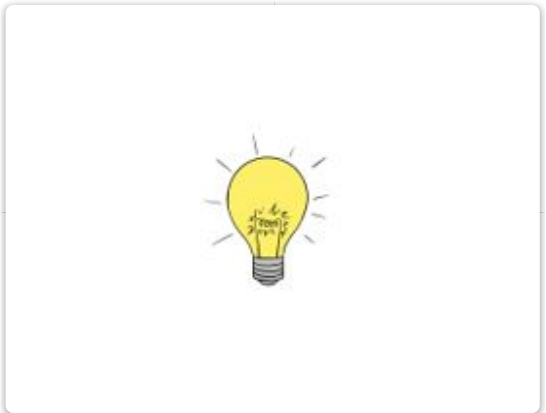

Option 4

27.

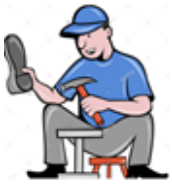

23. Which Community helper is this?

Mark only one oval.

- Barber
- Doctor
- Sweeper
- Cobbler

28. 24. Complete the series:

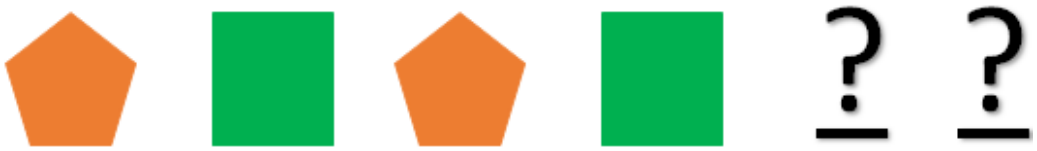

Mark only one oval.

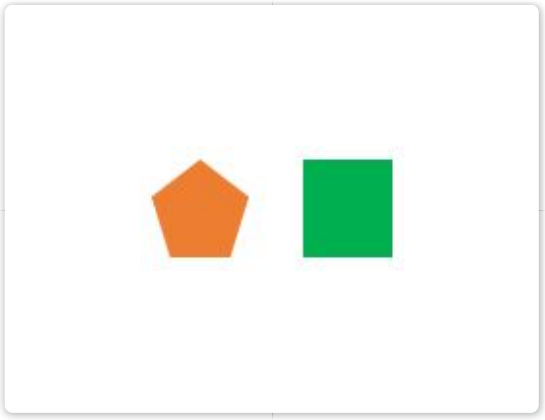

A

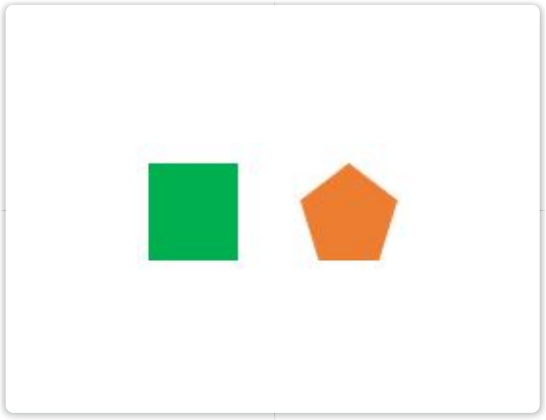

B

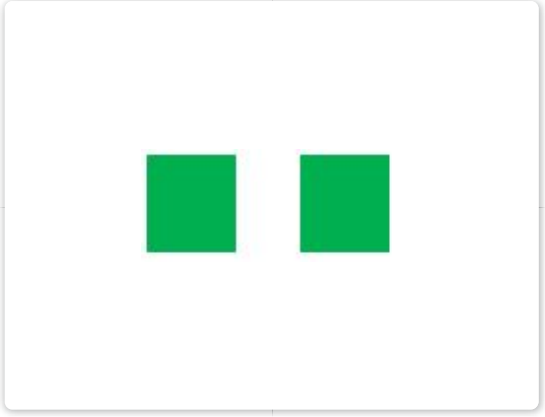

C

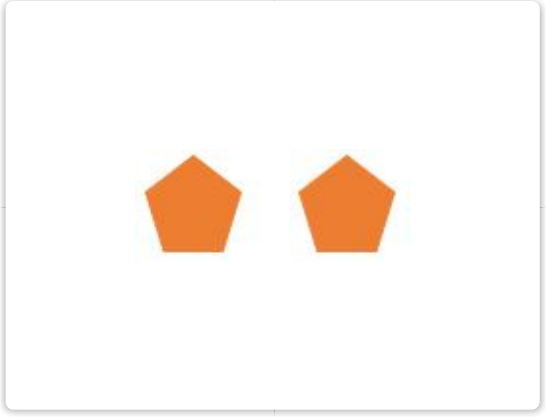

D

29. 25. Complete the series.

45, 46, 47, 48, _____,50,51

Mark only one oval.

- 48
- 49
- 50
- 58

30.

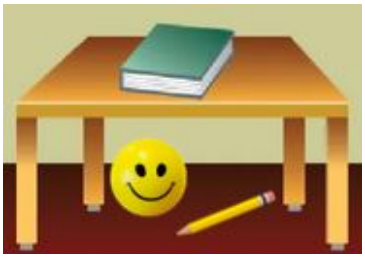

26. Which object is on the table?

Mark only one oval.

- Book
- Ball
- Pencil
- None of These

31.

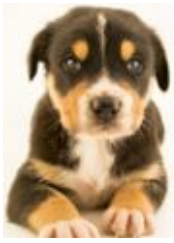

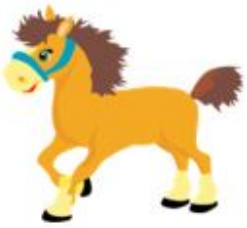

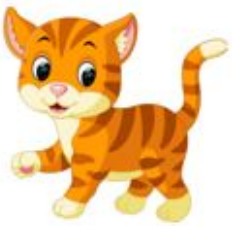

27. What is on the left?

Mark only one oval.

- Cat
- Dog
- Horse
- None of these

32.

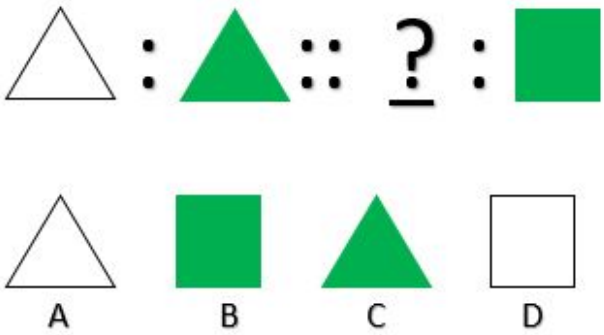

28. What will come in place of "?":

Mark only one oval.

- A
- B
- C
- D

33. 29. Complete the series.

A, a, B, b, C, c, D, d, E, __, F, f, G, g

Mark only one oval.

- E
- e
- f
- None of These

34.

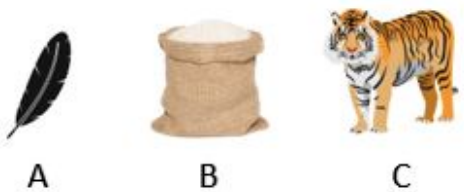

30. Which one is the lightest?

Mark only one oval.

- A
- B
- C
- Can't Say

35.

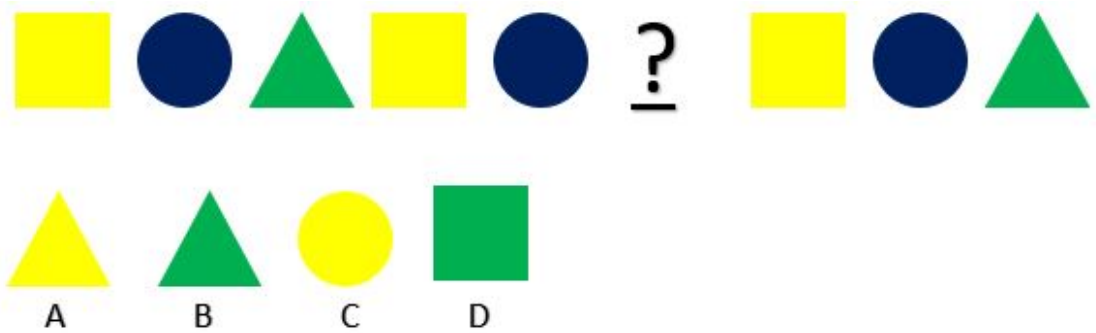

31. Complete the missing shape

Mark only one oval.

- A
- B
- C
- D

36.

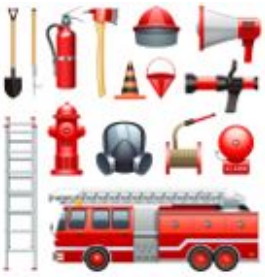

32. Which community helper uses below tools?

Mark only one oval.

- Cobbler
- Sweeper
- Firefighter
- Carpenter

37.

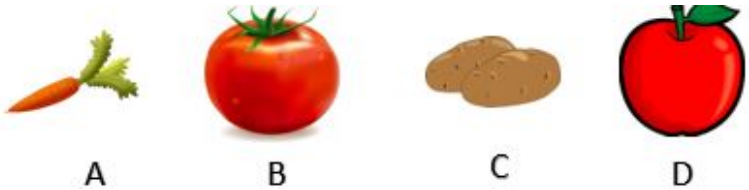

33. Find the odd one out.

Mark only one oval.

- A
- B
- C
- D

38.

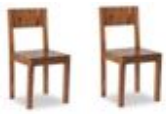

34. How many legs do 2 chairs have ?

Mark only one oval.

- 2
- 4
- 6
- 8

39.

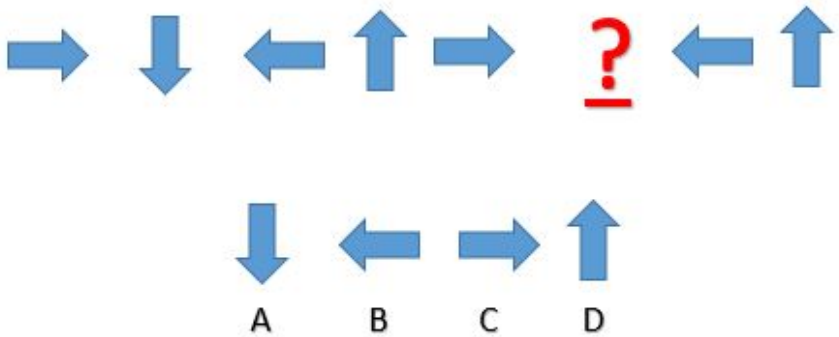

35. Complete the missing series.

Mark only one oval.

- A
- B
- C
- D

40.

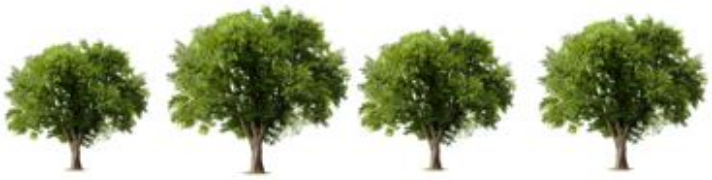

36. Which is the smallest tree?

Mark only one oval.

- A
- B
- C
- D

41.

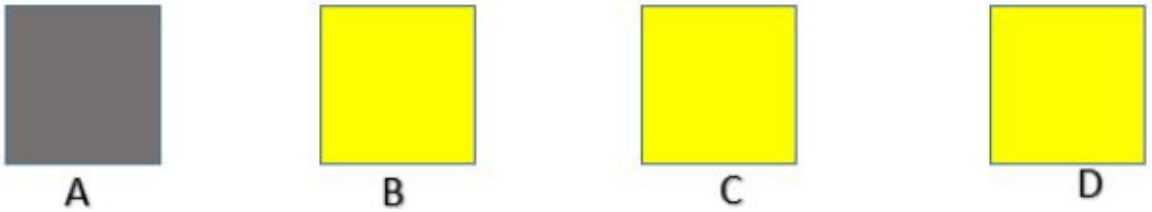

37. Find the odd one out:

Mark only one oval.

- A
- B
- C
- D

42.

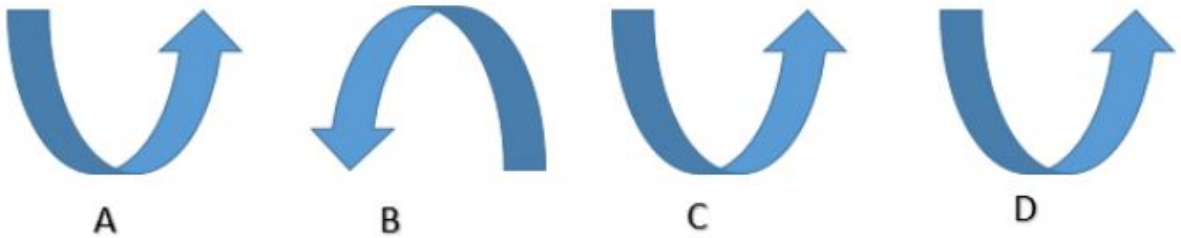

38. Find the odd one out:

Mark only one oval.

- A
- B
- C
- D

43. 39. What will come next in the below pattern?

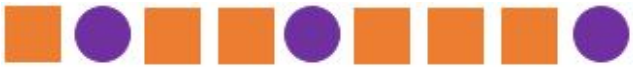

Mark only one oval.

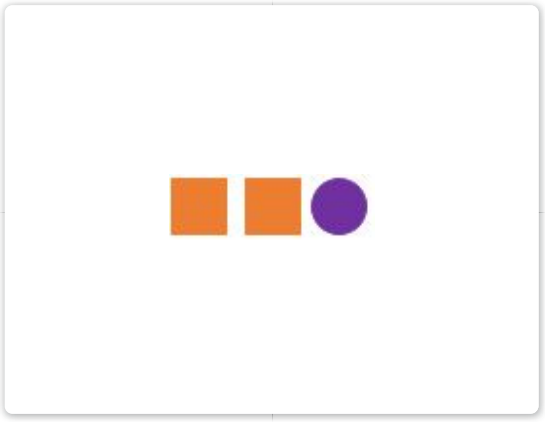

Option 1

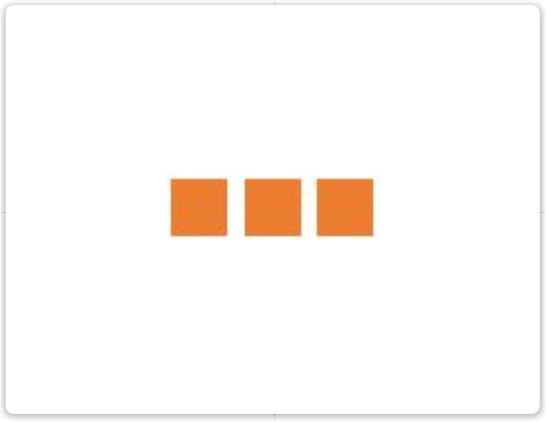

Option 2

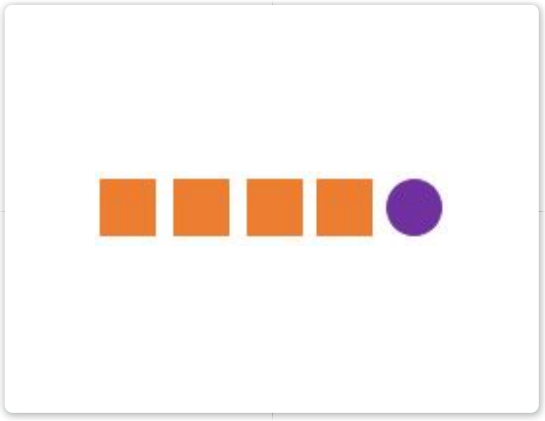

Option 3

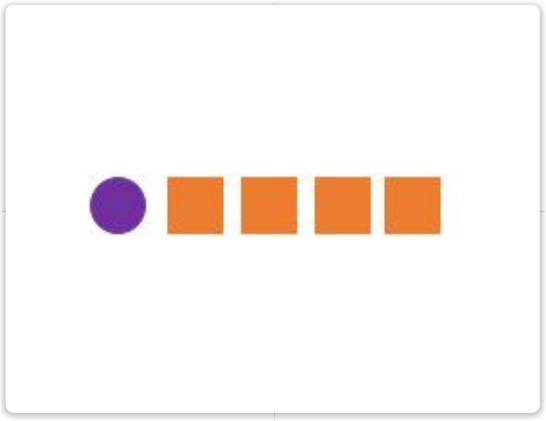

Option 4

44.

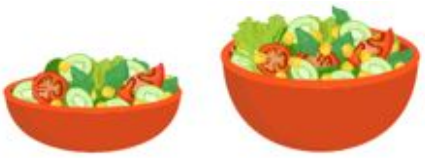

40. Which one holds more?

A B

Mark only one oval.

- A
- B
- Both hold Equal

Real Life Problems

All question are mandatory. Please note there is no negative marking:

45. Q 41: If thief enters your house, whom will you call:

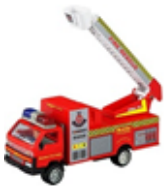

A

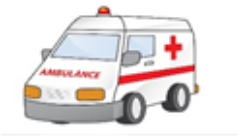

B

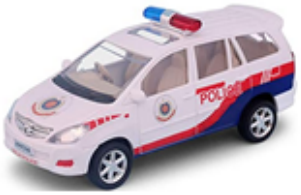

C

Mark only one oval.

- A
- B
- C
- None of the above

46.

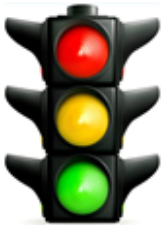

Q 42: RED light means :

Mark only one oval.

- Go
- Stop
- Wait

47.

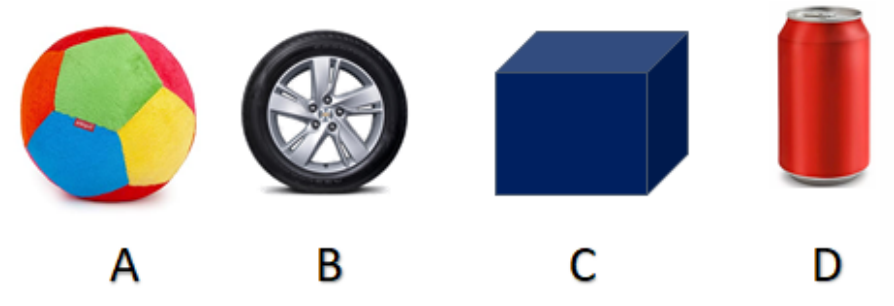

Q 43: Which one cannot roll:

Mark only one oval.

- A
- B
- C
- D

48.

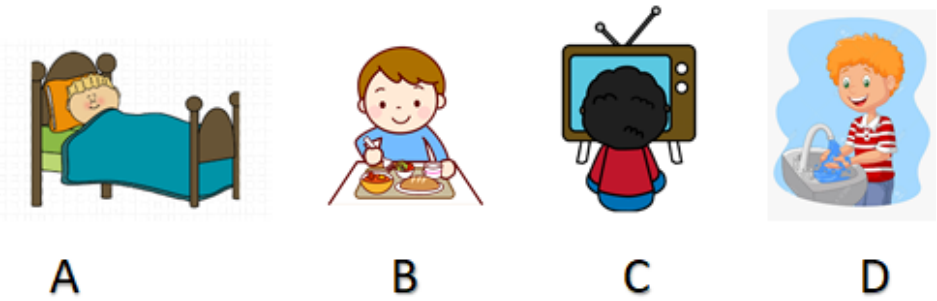

Q 44: What will you do first, after coming back home from playing?

Mark only one oval.

- A
- B
- C
- D

49.

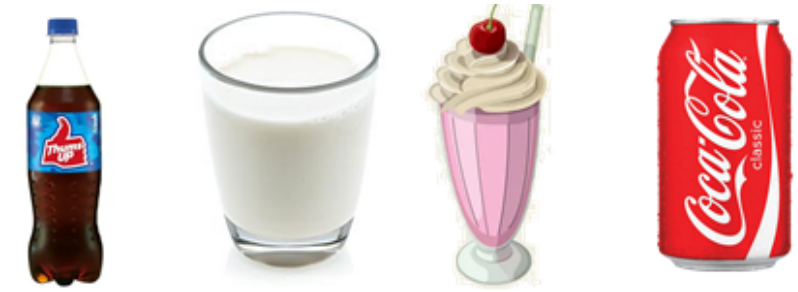

Q 45: Which one is good for health?

A B C D

Mark only one oval.

- A
- B
- C
- D

50.

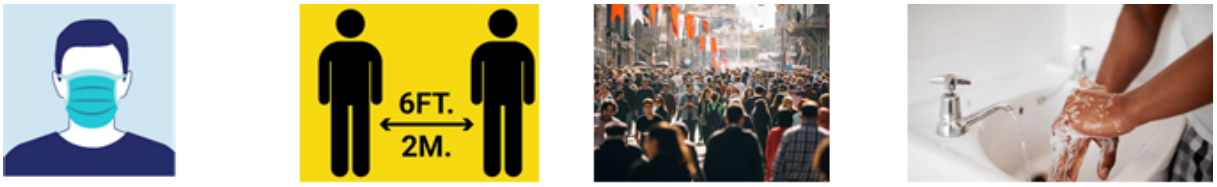

Q 46: To save yourself from CORONA virus, what you should NOT do?

A B C D

Mark only one oval.

- A
- B
- C
- D

51. Q 47: Which one is not found in classroom

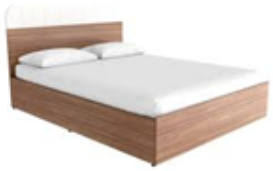

A

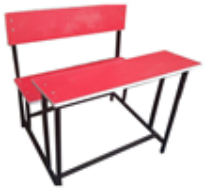

B

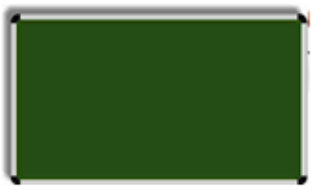

C

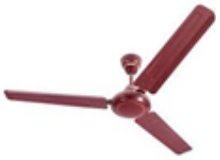

D

Mark only one oval.

- A
- B
- C
- D

52. Q 48: Which one is not safe for kids?

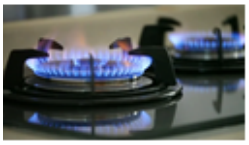

A

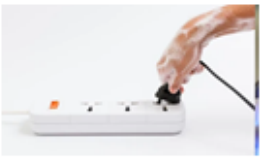

B

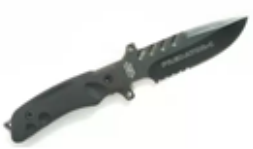

C

Mark only one oval.

- A
- B
- C
- All of the above

53. Q 49: If you meet a stranger, you should :

Mark only one oval.

- Share food with him
- Play with him
- Talk to him
- Refuse to go with him.

54. Q 50: To buy pen and notebook, where should you go?

Mark only one oval.

- Medical Store
- Stationary Shop
- Grocery Shop
- Cake Shop

This content is neither created nor endorsed by Google.

Google Forms